Year 5 Homework due Thursday 1st February 2024

English Reading – Please make sure that you are reading every day and your reading record is signed.

Spelling

https://www.edshed.com/en-gb/login

1. Conferring
2. Difference
3. Inference
4. Preference
5. Preferred
6. Referee
7. Reference
8. Referring
9. Transference
10. Transferring

Maths

Log on to My Maths https://login.mymaths.co.uk/login

Times Tables Rockstars Times Tables Rock Stars: Play (ttrockstars.com)

7)

5	4	3	3	

8)

5	1	3	7	

9)

7	4	3	9	

10) Work out the missing numbers.

a)

		3	4	r
4	5	1	1	

b)

	2		4	r
3		2 5	1	

c)

	2		3	r
4		1 3	1	

11) Which calculation is the odd one out?

Explain your reasoning.

453 ÷ 3	485 ÷ 4	456 ÷ 3	726 ÷ 6

_____

_____

_____

12) 127 children from Twinkl school are going to watch a football match. 9 children can fit in a minibus.

How many minibuses are needed to take all the children?

_____ minibuses are needed.