Year Group: 2
Date: Wednesday 13th May 2020

Subject	Lesson focus/objective (I can….)	Activity and/or instructions
Reading/ Phonics	I can infer meaning from an image.	1. Look at the image on page 2. Answer the questions below 2. Send your answers to me for checking.
Mathematics	I can interpret pictograms.	Start with: https://central.espresso.co.uk/espresso/primary_uk/subject/module/activity/item893113/grade1/module883307/index.html See activities on page 3 and page 4.
Writing	I can answer questions about the book.	Listen again to the story here: https://www.youtube.com/watch?v=XRany_OScms Task: Answer the questions on page 5. 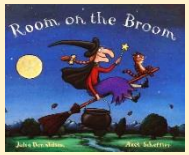
Other	I can enquire to discuss similarities and differences about experiences in the past.	1. Look at the information and pictures on Victorian and modern Seaside holidays from page 6. 2. Complete the 'same and different' activity on page 8.- writing down the similarities and differences between Victorian and modern-day seaside holidays.

Please read daily and complete your reading record. You can access Accelerated Reader clicking here and putting in your user name and password: https://ukhosted2.renlearn.co.uk/1894742/ You may find that some of your books at home are also on Accelerated Reader, so re-read them and give the quiz a go.

Year Group: 2
Date: Wednesday 13th May 2020

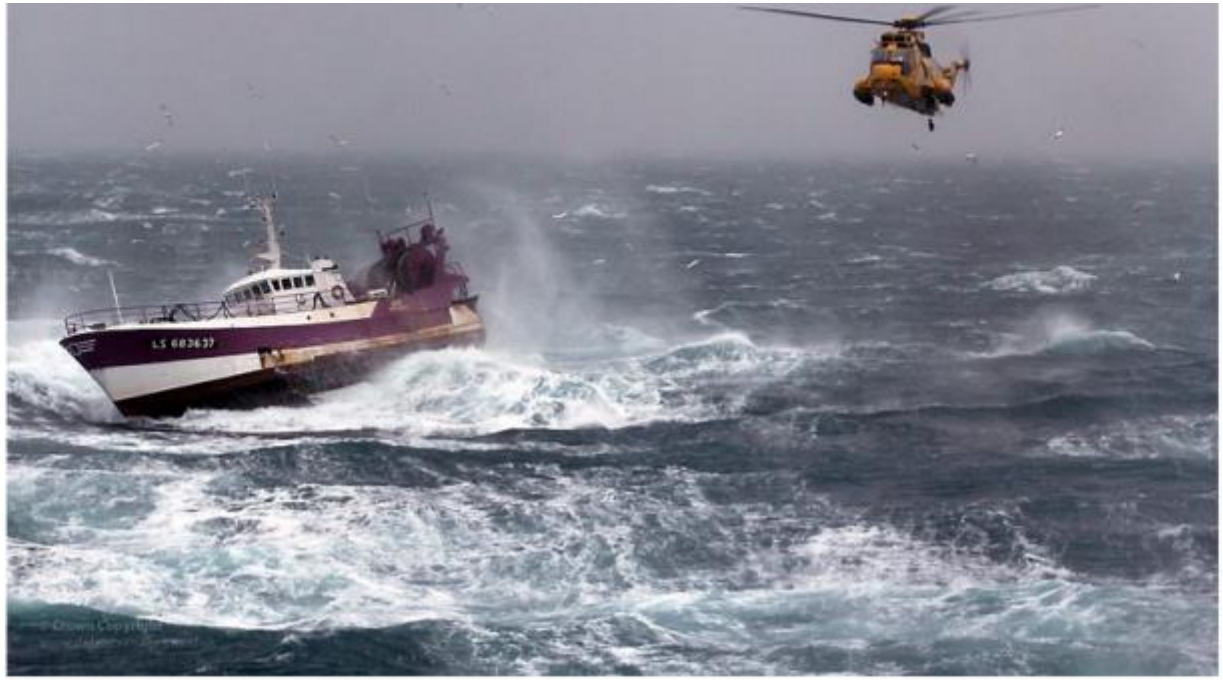

Why is the helicopter flying towards the boat?
Who do you think is in the helicopter?
How might the people on the boat be feeling?
What impact is the weather having on this scene?

Year Group: 2
Date: Wednesday 13th May 2020

Favourite Fruit

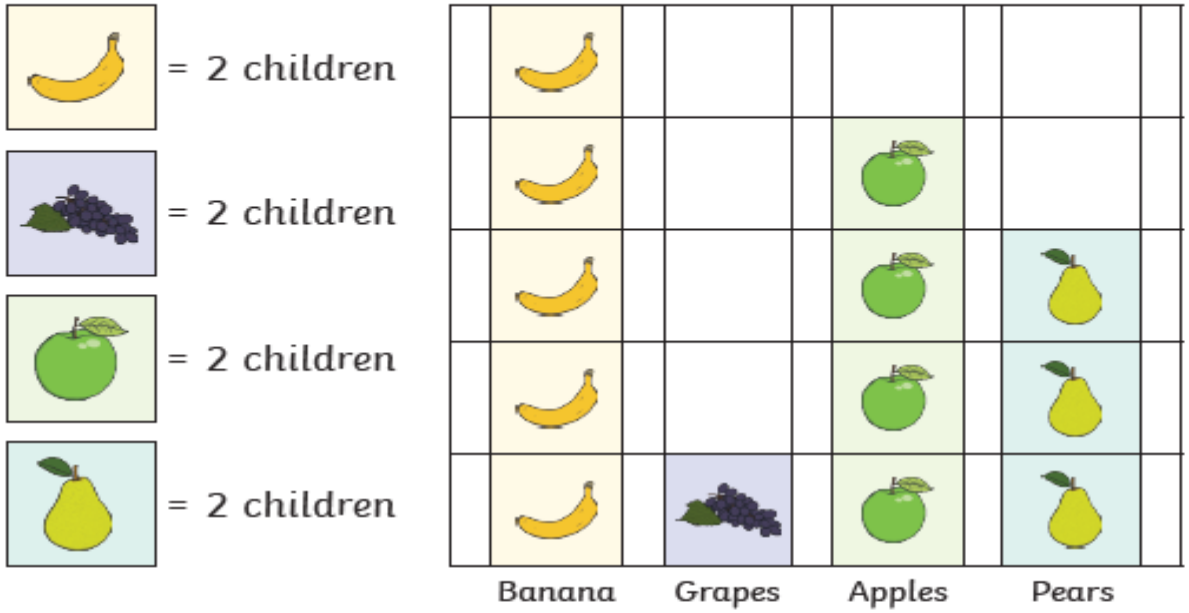

Answer the following questions.

What is the favourite fruit? _____

How many children chose apples as their favourite fruit? _____

How many more children chose bananas than grapes, as their favourite fruit? _____

How many children chose apples or pears as their favourite fruit? _____

Year Group: 2
Date: Wednesday 13th May 2020

Complete the pictogram using the data given.

Name	Tally
Teddy	||
Annie	卌 ||||
Amir	卌
Whitney	卌 |

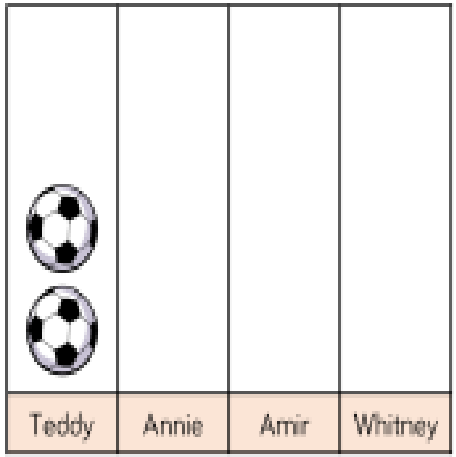

Key

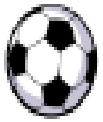
= 1 goal

Use the tally chart to help you complete the pictogram.

Fruit	Tally
Banana	卌 |
Grape	||||
Pear	卌 |||
Apple	|||

Fruit	
Banana	
Grape	
Pear	
Apple	

Key

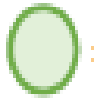
= ____

Year Group: 2
Date: Wednesday 13th May 2020

Room on the broom

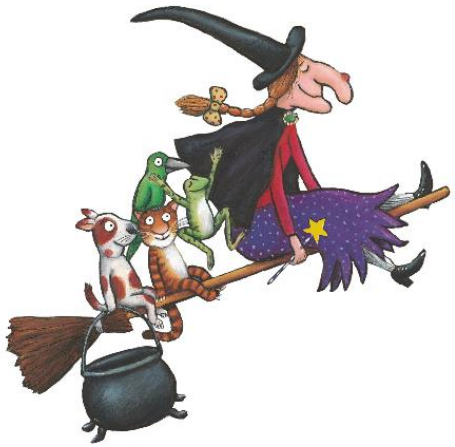

1. Who is the main character in the story?

2. What is the first thing that the wind blew off the witch?

3. Who found the witch’s hat?

4. Who found the witch’s bow?

5. Who found the witch’s wand?

6. What happened to the animals when the broom broke?

7. What is your favourite part of the story? Why?

Year Group: 2
Date: Wednesday 13th May 2020

Seasides Past and Present

Victorian Seaside Holidays

Whole Class

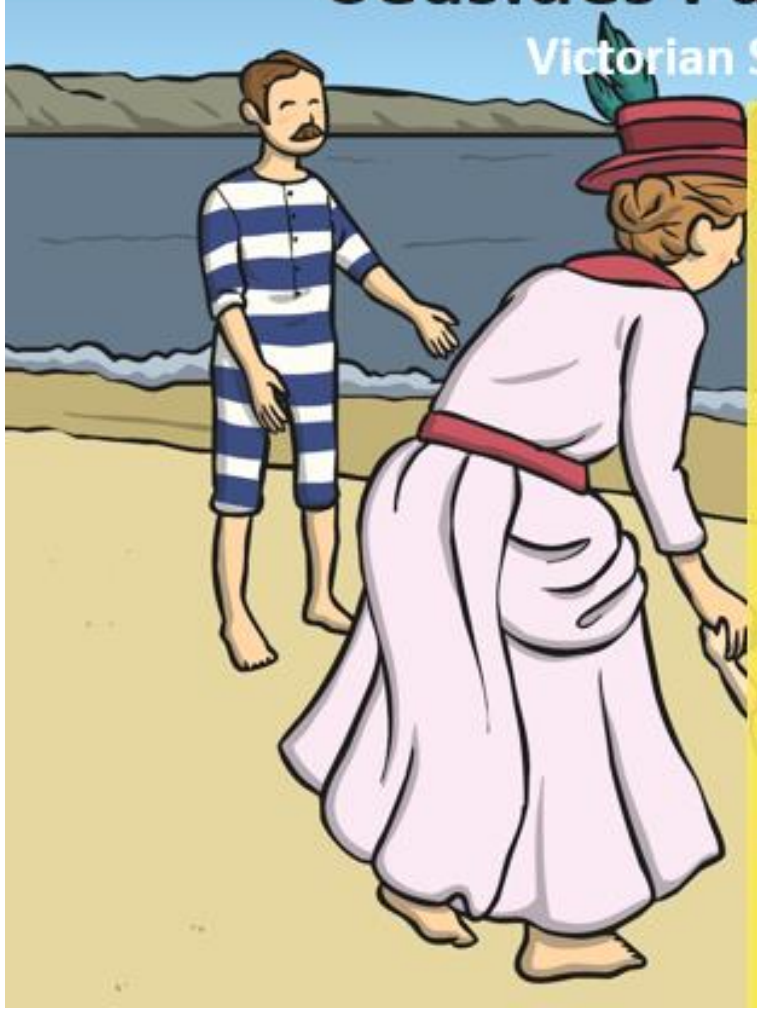

Seaside holidays back then were very different. Most Victorians would go to a British seaside, such as Blackpool because flying to another country wasn't an option.

They believed that the seaside air was good for you.

Some beaches were divided for men and women.

Sunbathing wasn't in fashion back then, so the Victorians would go to the beach fully clothed. 'Sea bathing' was done instead.

Beaches were a lot cleaner back then as there weren't as many packaged foods and snacks.

Year Group: 2
Date: Wednesday 13th May 2020

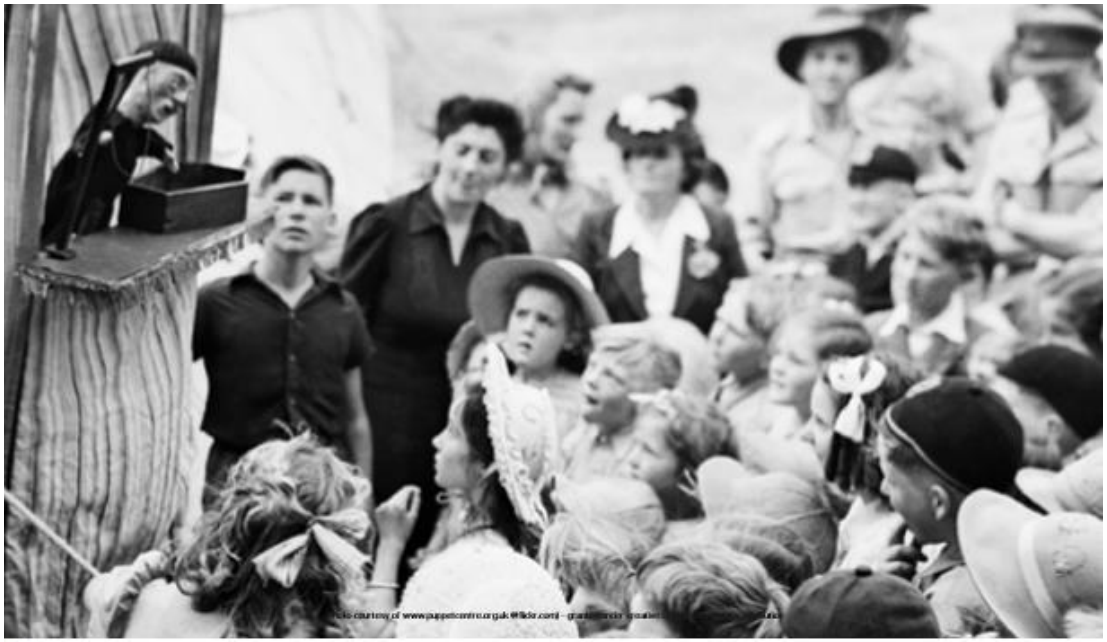

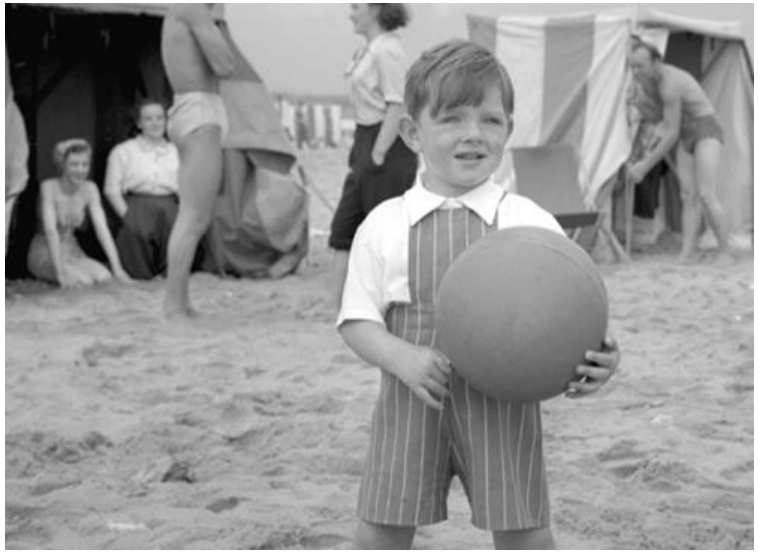

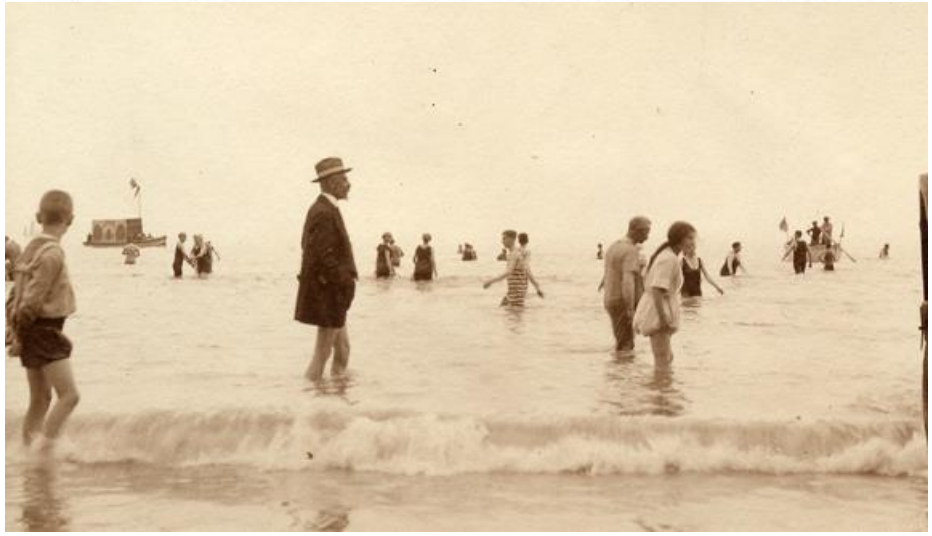

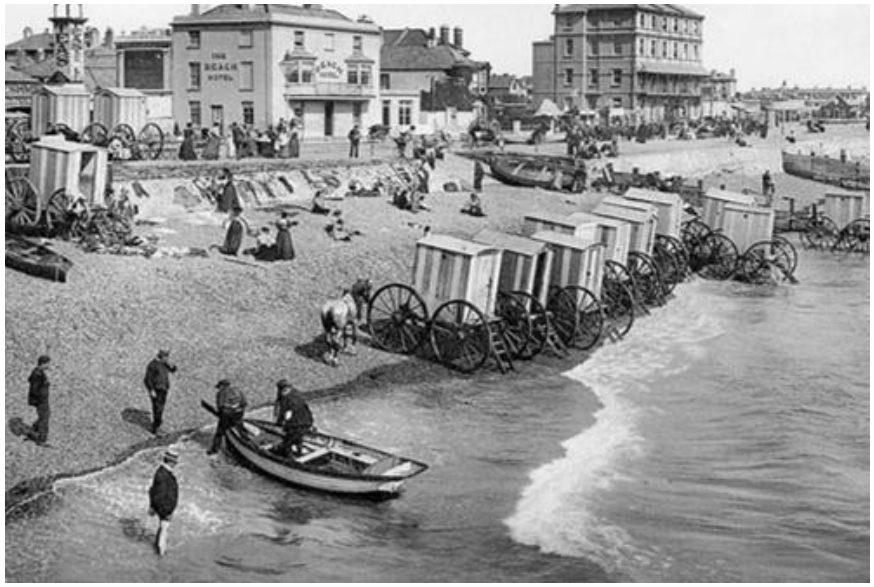

Year Group: 2
Date: Wednesday 13th May 2020

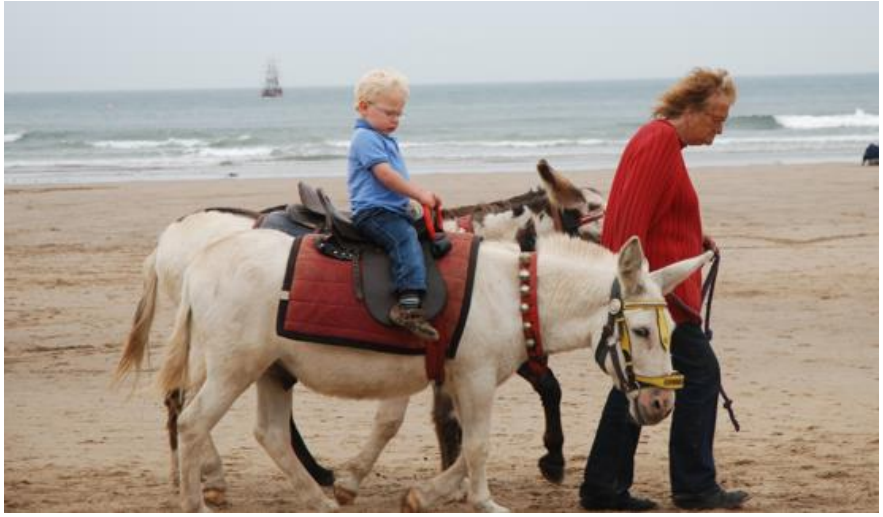

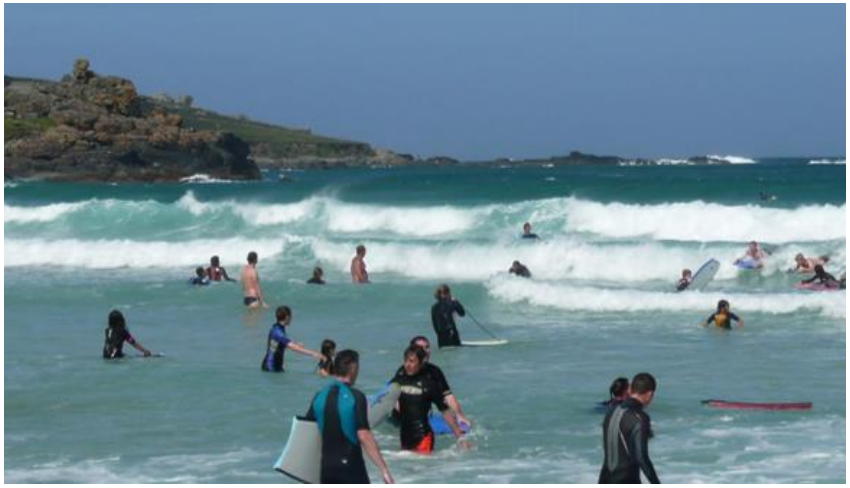

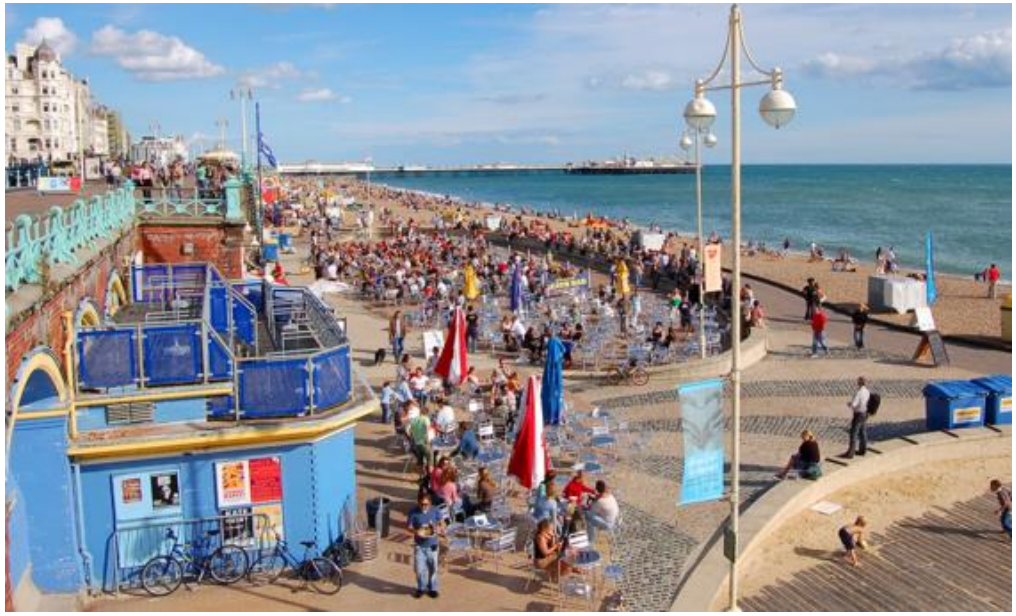

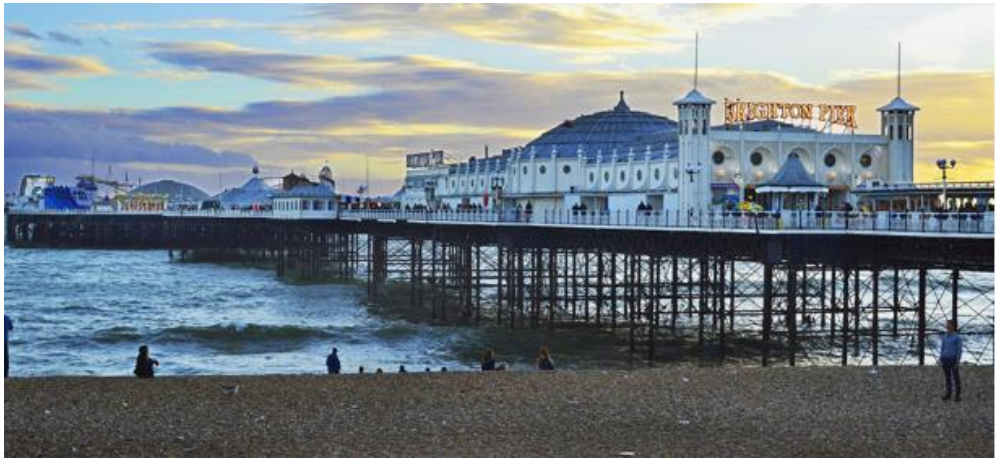

Year Group: 2
Date: Wednesday 13th May 2020

Same or Different?

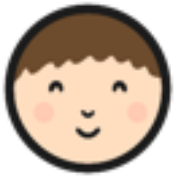

Same	Different